Name: Date:

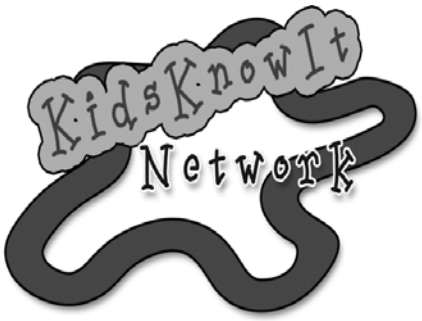

Thousands of Free Worksheets On KidsKnowIt.com

Show the time for each clock.

1.
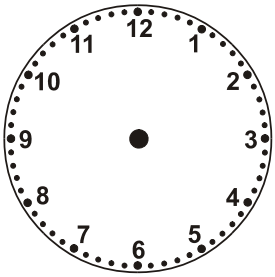
7:10

2.
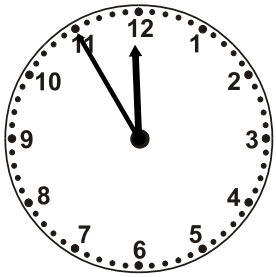

3.
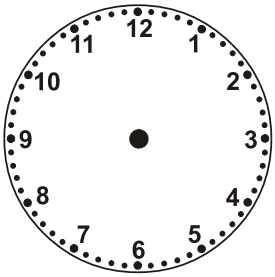
9:35

4.
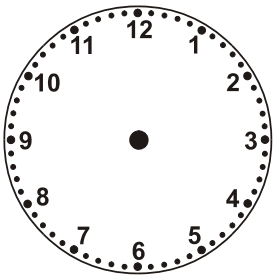
4:35

5.
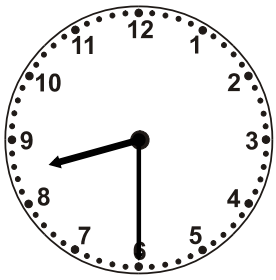

6.
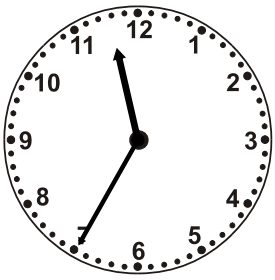

7.
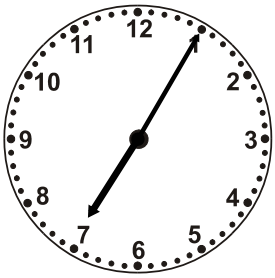

8.
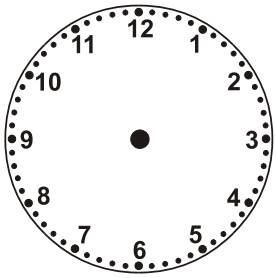
10:20

9.
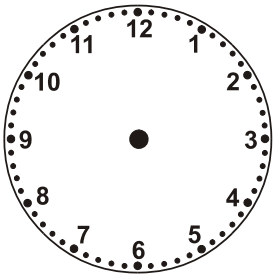
1:15

10.
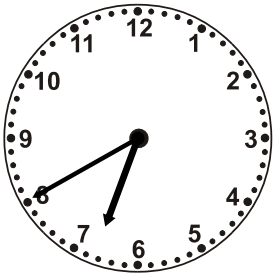

11.
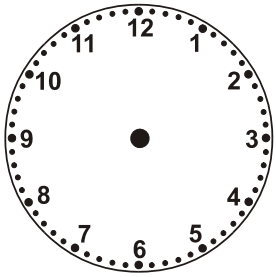
8:35

12.
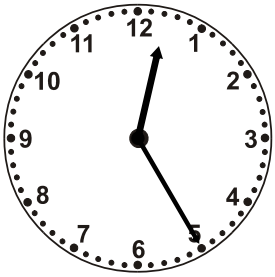

All content copyright © The KidsKnowIt Network May Be Copied For Educational Use (Not Commercial)